CHAPTER 17

INTRODUCTION TO GRAPHS

1.

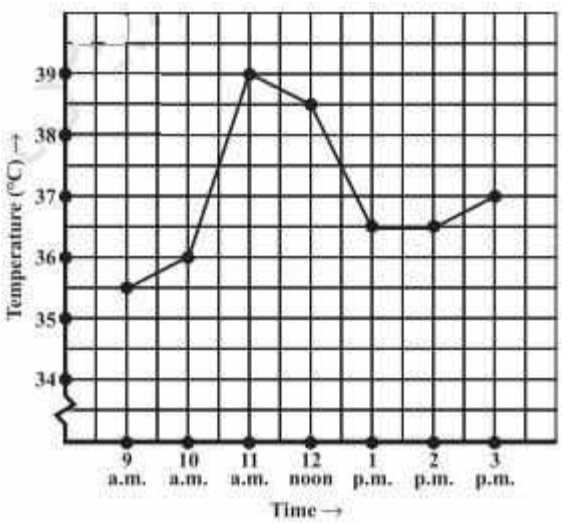

The following graph shows the temperature of a patient in a hospital, recorded every hour.

(a) What was the patient's temperature at 1 p.m.?

(b) When was the patient's temperature 38.5° C?

(c) The patient's temperature was the same two times during the period given. What were these two times?

(d) What was the temperature at 1.30 p.m.? How did you arrive at your answer?

(e) During which periods did the patient's temperature show an upward trend?

Solution:

(a) The patient's temperature was 36.5°C at 1 p.m.

(b) The patient's temperature was 38.5°C at 12 noon.

(c) The patient's temperature was same at 1 p.m. and 2p.m (d) The temperature at 1.30 p.m. is 36.5°C.

The point between 1p.m.and 2 p.m., the x-axis is equidistant from the two points showing 1 p.m. and 2 p.m. So, it represents 1.30 p.m. Similarly, the point on the y-axis, between 36°C and 37°C, represents 36.5°C.

(e) The patient's temperature showed an upward trend from 9 a.m. to 11 a.m. and from 2 p.m. to 3 p.m.

2.

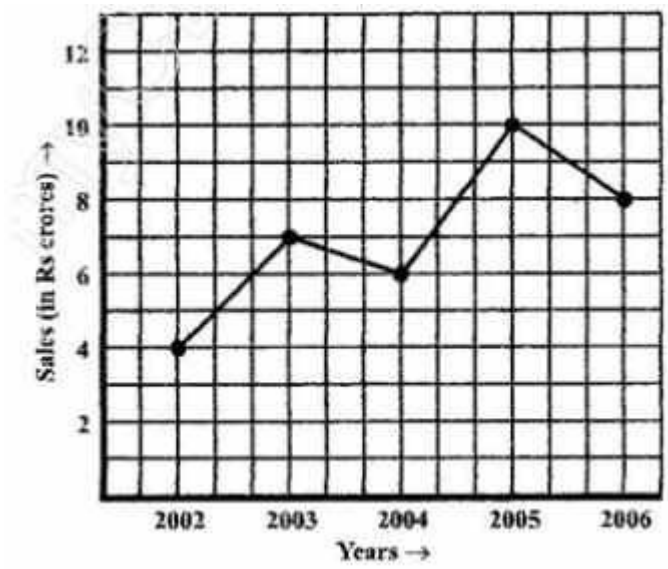

The following line graph shows the yearly sales figures for a manufacturing company.

(a) What were the sales in (i) 2002 (ii) 2006?

(b) What were the sales in (i) 2003 (ii) 2005?

(c) Compute the difference between the sales in 2002 and 2006.

(d) In which year was there the greatest difference between the sales as compared to the previous year?

Solution:

(a) The sales in

(i) 2002 was Rs. 4 crores and (ii) 2006 was Rs. 8 crores

(b) The sales in

(i) 2003 was Rs. 7 crores and (ii) 2005 was Rs. 10 crores.

(c) The difference of sales in 2002 and 2006 = Rs. 8 crores–Rs. 4 crores= Rs. 4 crores

(d) In the year 2005, there was the greatest difference between the sales, and compared to its previous year, which is (Rs. 10 crores –Rs. 6 crores) = Rs. 4 crores

3.

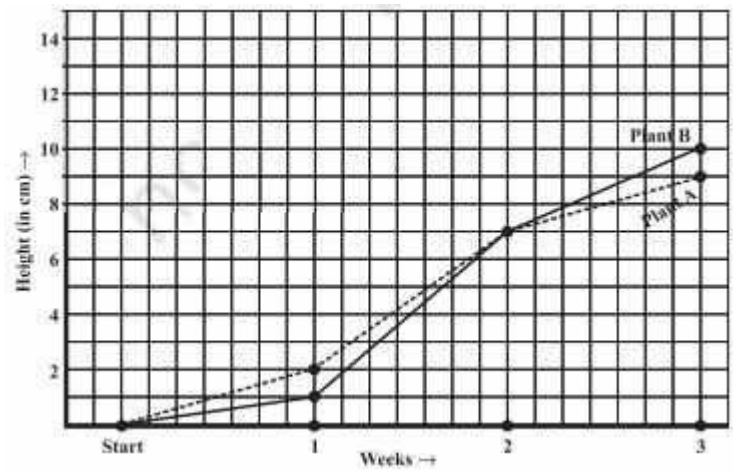

For an experiment in Botany, two different plants, plant A and plant B, were grown under similar laboratory conditions. Their heights were measured at the end of each week for 3 weeks. The results are shown by the following graph.

(a) How high was Plant A after (i) 2 weeks (ii) 3 weeks?

(b) How high was Plant B after (i) 2 weeks (ii) 3 weeks?

(c) How much did Plant A grow during the 3rd week?

(d) How much did Plant B grow from the end of the 2nd week to the end of the 3rd week?

(e) During which week did Plant A grow most?

(f) During which week did Plant B grow least?

(g) Were the two plants of the same height during any week shown here? Specify.

Solution:

(a)

(i) Plant A was 7 cm high after 2 weeks.

(ii) After 3 weeks, it was 9 cm high.

(b)

(i) Plant B was also 7 cm high after 2 weeks.

(ii) After 3 weeks, it was 10 cm high.

(c) Plant A grew=9 cm–7 cm = 2 cm during 3rd week

(d) Plant B grew from end of the 2nd week to the end of the 3rdweek = 10cm–7cm= 3cm

(e) Plant A grew the highest during the second week.

(f) Plant B grew the least during first week.

(g) Yes. At the end of the second week, plants A and B were of the same height, which is 7 cm.

4.

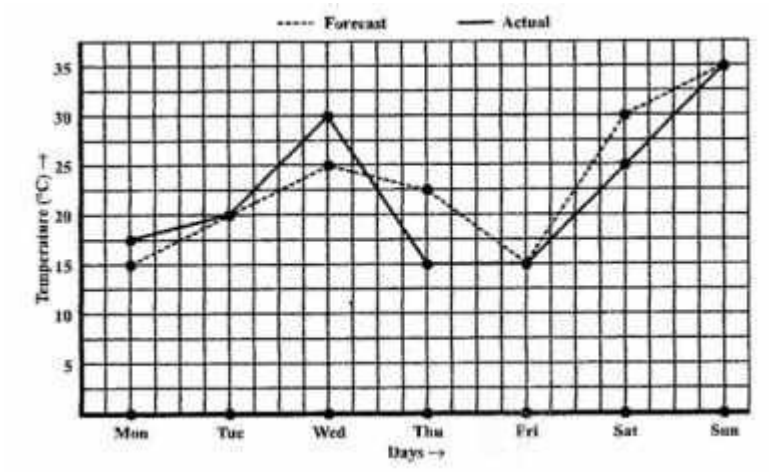

The following graph shows the temperature forecast and the actual temperature for each day of the week.

(a) On which days was the forecast temperature the same as the actual temperature?

(b) What was the maximum forecast temperature during the week?

(c) What was the minimum actual temperature during the week?

(d) On which day did the actual temperature differ the most from the forecast temperature?

Solution:

(a) On Tuesday, Friday and Sunday, the forecast temperature was same as the actual temperature.

(b) The maximum forecast temperature was 35°C.

(c) The minimum actual temperature was 15°C.

(d) The actual temperature differed the most from the forecast temperature on Thursday.

5. Use the tables below to draw linear graphs

(a) The number of days a hillside city received snow in different years.

Year	2003	2004	2005	2006
Days	8	10	5	12

(b) Population (in thousands) of men and women in a village in different years.

Year	2003	2004	2005	2006	2007
No. of Men	12	12.5	13	13.2	13.5
No. of Women	11.3	11.9	13	13.6	12.8

Solution:

(a)

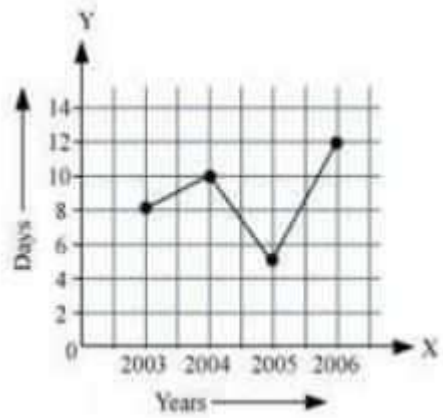

Consider “Years” along the x-axis and “Days” along the y-axis. Using the given information, the linear graph will look like this:

(b)

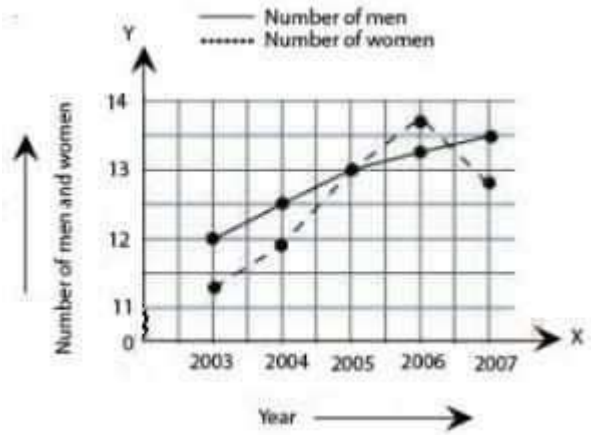

Consider “Years” along the x-axis and “No. of Men and No. of Women” along the y-axis (2 graphs). Using the given information, the linear graph will look like this:

6.

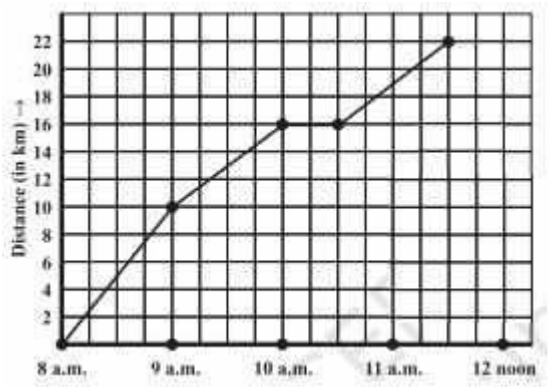

A courier person cycles from a town to a neighboring suburban area to deliver a parcel to a merchant. His distance from the town at different times is shown by the following graph.

(a) What is the scale taken for the time axis?

(b) How much time did the person take for the travel?

(c) How far is the place of the merchant from the town?

(d) Did the person stop on his way? Explain.

(e) During which period did he ride fastest?

Solution:

(a) 4 units = 1 hour

(b) The person took 3 ½ hours for the travel.

(c) It was 22 km far from the town.

(d) Yes, this has been indicated by the horizontal part of the graph. He stayed from 10 a.m. to 10.30 a.m.

(e) He rides the fastest between 8 a.m. and 9 a.m.

7.

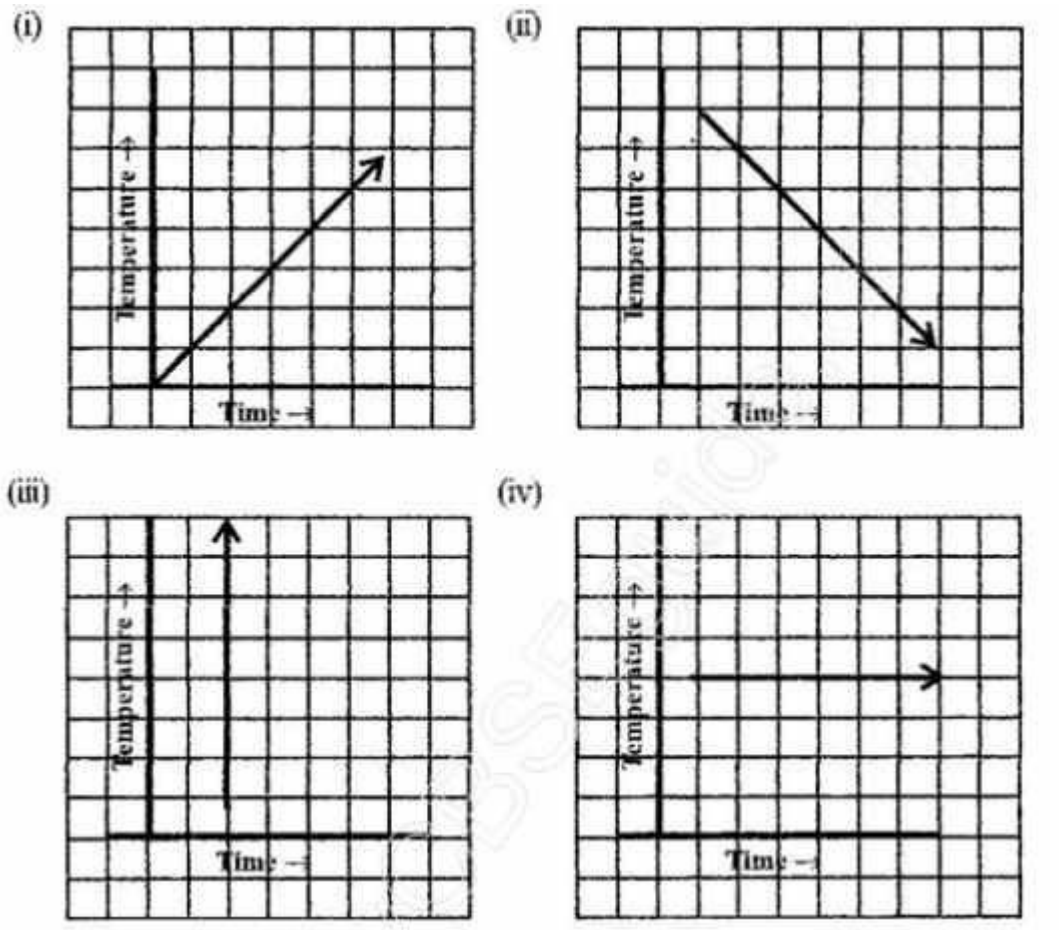

Can there be a time-temperature graph as follows? Justify your answer.

Solution:

(i) It is a time-temperature graph. It is showing the increase in temperature as time increases.

(ii) It is a time-temperature graph. It is showing the decrease in temperature as time increases.

(iii) The graph figure (iii) is not possible since the temperature is increasing very rapidly, which is not possible.

(iv) It is a time-temperature graph. It is showing constant temperature.

EXTRA QUESTION 2

1. **Draw the graphs for the following tables of values, with suitable scales on the axes.**

(a) Cost of apples.

No. of apples	1	2	3	4	5
Cost (in Rs.)	5	10	15	20	25

(b) Distance travelled by car.

Time (in hours)	6 a.m.	7 a.m.	8 a.m.	9 a.m.
Distance (in km)	40	80	120	160

(i) How much distance did the car cover during the period 7.30 a.m. to 8 a.m.?

(ii) What was the time when the car had covered a distance of 100 km since its start?

(c) Interest on deposits for a year.

Deposit (in Rs.)	1000	2000	3000	4000	5000
Simple Interest (in Rs.)	80	160	240	320	400

(i) Does the graph pass through the origin?

(ii) Use the graph to find the interest on Rs 2500 for a year.

(iii) To get an interest of Rs. 280 per year, how much money should be deposited?

Solution:

Mark "number of apples" on the x-axis and "cost" on the y-axis. The graph is

(a)

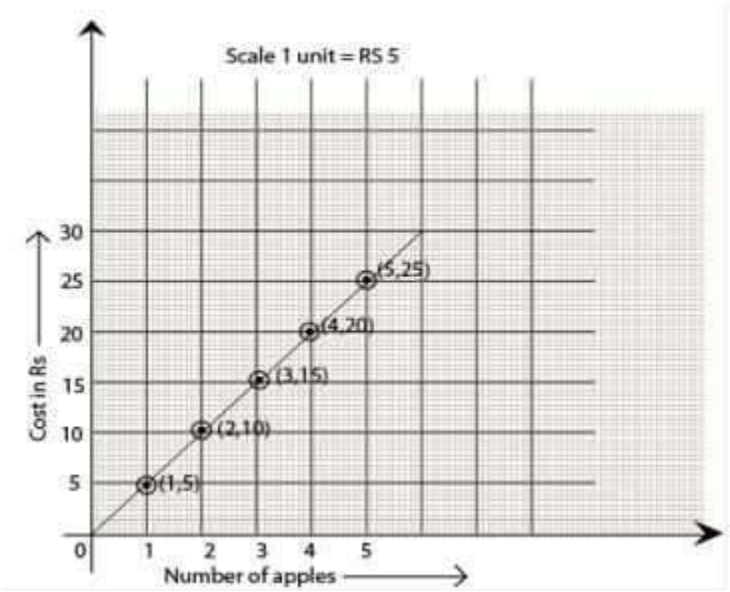

(b)

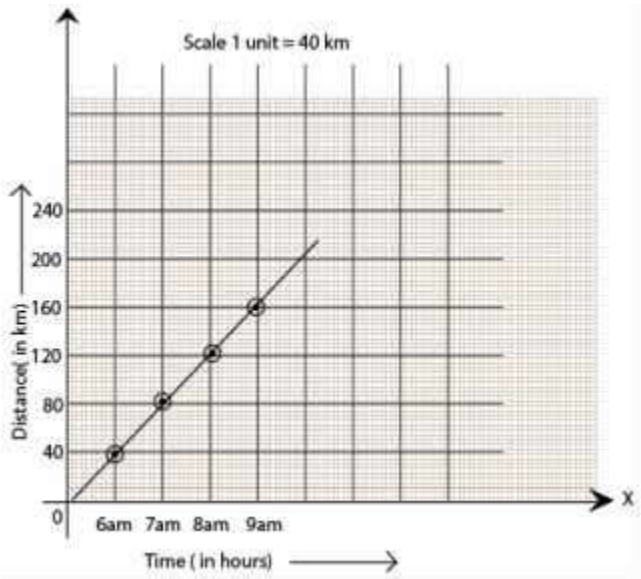

Represent the "time" on the x-axis and "distance" on the y-axis.

(i) The car covered a distance of 20 km.

(ii) It was 7.30 am, when it covered a distance of 100 km.

(c)

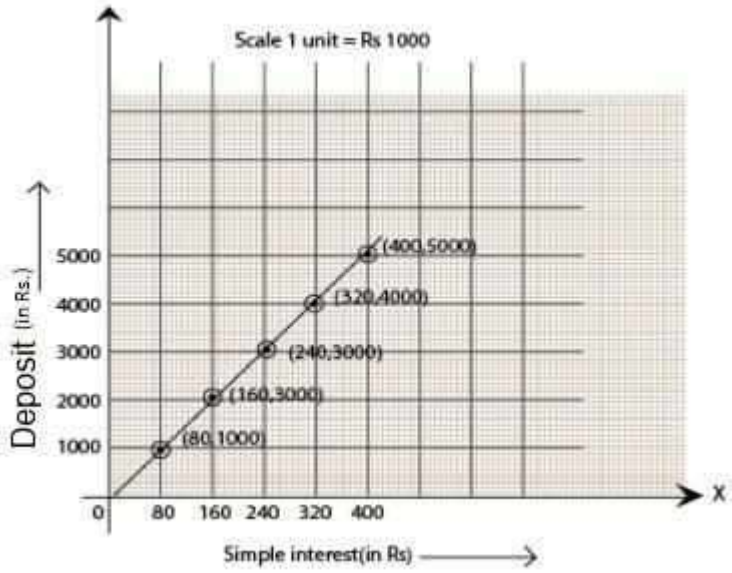

Represent "Deposit" on the y-axis and "simple interest" on the x-axis.

(i) Yes, the graph passes through the origin.

(ii) Interest on Rs. 2500 is Rs. 200 for a year.

(iii) Rs. 3500 should be deposited for the interest of Rs. 280.

2. Draw a graph for the following.

(i)

Side of square(in cm	2	3	3.5	5	6
Perimeter (in cm)	8	12	14	20	24

Is it linear graph?

(ii)

Side of square (in cm	2	3	4	5	6
Area (in cm^2)	4	9	16	25	36

Is it a linear graph?

Solution:

(i)

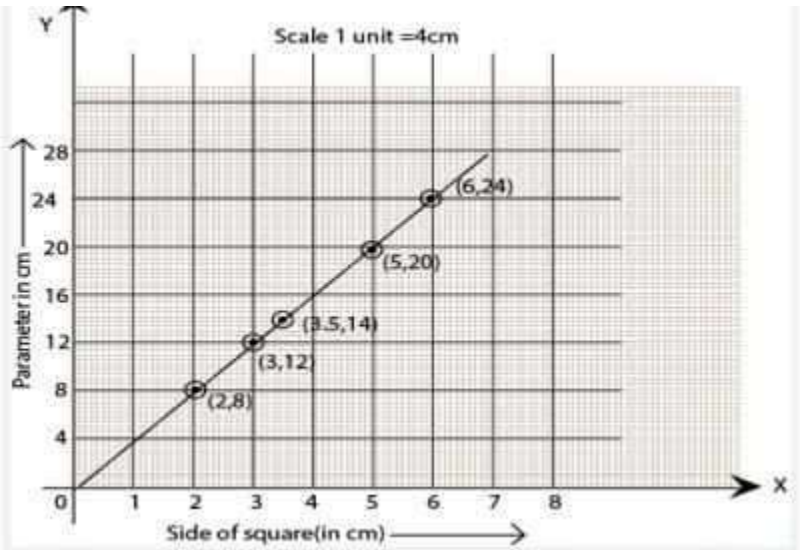

Yes, it is a linear graph.

(ii)

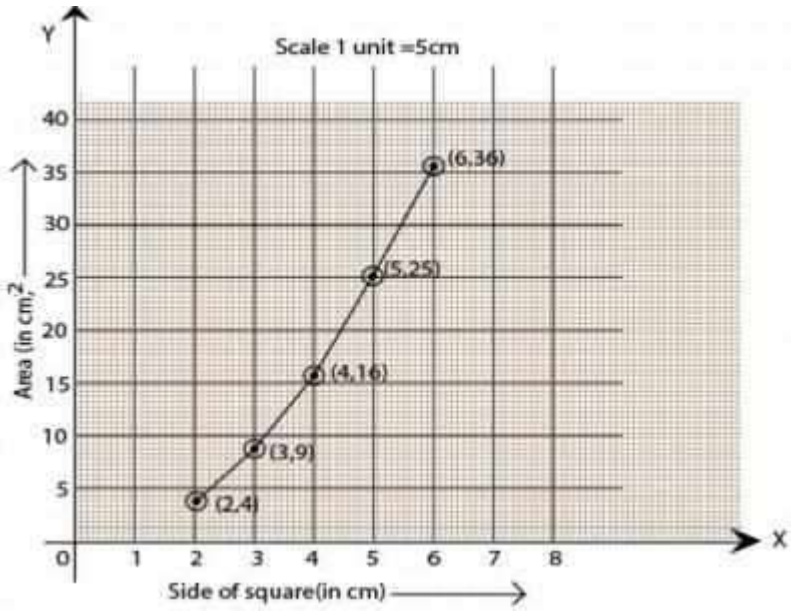

No, it is not a linear graph because the graph does not provide a straight line.

Y
Scale 1 unit =5cm
40
35
30
25
20
15
10
5
0
1
2
3
4
5
6
7
8
X
(6,36)
(5,25)
(4,16)
(3,9)
(2,4)
Area (in cm)^2
Side of square(in cm)